Multiplication Concept Builder 6.2

3	x	4	=	12
Groups	of	"Things"		TOTAL

Draw the **FACT**. Cross out extra groups. For the "things" in each group, draw ✓, ☺, ♥, etc.

____ +____+ ____+____ +____+____+____+____ +____

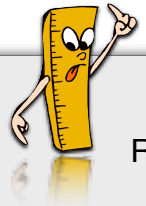

Multiplication is **REPEATED ADDITION**!

Rewrite the fact: ____ X ____ = ____

Write the **COMMUTATIVE**: ____ X ____ = ____

Write the fact here.

Write the commutative here.

Draw the **COMMUTATIVE**. Cross out extra groups. For the "things" in each group, draw ✓, ☺, ♥, etc.

____ +____+ ____+____ +____+____+____+____ +____

Below are the **ARRAYS** for the fact and commutative. Record the factors: the number of groups (rows) and "things" (circles per row). Then write the product (total). The fact has been done for you.

ARRAY for 3X4

1	2	3	4
1	2	3	4
1	2	3	4

Fact

3 X 4 = 12

Groups of "Things" = Product
(Rows of Circles) *Total*

Your Turn!

ARRAY for 4X3

1	2	3
1	2	3
1	2	3
1	2	3

Commutative

____ X ____ = ____

Groups of "Things" = Product
(Rows of Circles) *Total*

Create a **FACT FAMILY**. Write the **FACTORS** in the circles. Write the **PRODUCT** in the boxes.

○ X ○ = □ □ ÷ ○ = ○

○ X ○ = □ □ ÷ ○ = ○

Copyright © 2007-2009, Factivation LLC. All Rights Reserved.