Multiplication Concept Builder 9.1

8	x	3	=	24
Groups	of	"Things"		TOTAL

Below are the **ARRAYS** for the fact and commutative. Record the factors: the number of groups (rows) and "things" (circles per row). Then write the product (total). The commutative has been done for you.

ARRAY for 3X8

1 2 3 4 5 6 7 8
1 2 3 4 5 6 7 8
1 2 3 4 5 6 7 8

Commutative

3 x 8 = 24

Groups of "Things" = Product
(Rows of Circles) *Total*

Your Turn!

ARRAY for 8X3

1 2 3
1 2 3
1 2 3
1 2 3
1 2 3
1 2 3
1 2 3
1 2 3

Fact

_____ x _____ = _____

Groups of "Things" = Product
(Rows of Circles) *Total*

Draw the **FACT**. Cross out extra groups. For the "things" in each group, draw ✓, ☺, ♥, etc.

____ +____+ ____+____ +____+____+____+____ +____

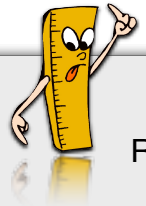

Multiplication is **REPEATED ADDITION**!

Rewrite the fact: _____ X _____ = _____

Write the **COMMUTATIVE**: _____ X _____ = _____

Write the fact here.

Write the commutative here.

Create a **FACT FAMILY**. Write the **FACTORS** in the circles. Write the **PRODUCT** in the boxes.

○ X ○ = □ □ ÷ ○ = ○

○ X ○ = □ □ ÷ ○ = ○

Draw the **COMMUTATIVE**. Cross out extra groups. For the "things" in each group, draw ✓, ☺, ♥, etc.

____ +____+ ____+____ +____+____+____+____ +____

Copyright © 2007-2009, Factivation LLC. All Rights Reserved.